Name: _____ Date: _____

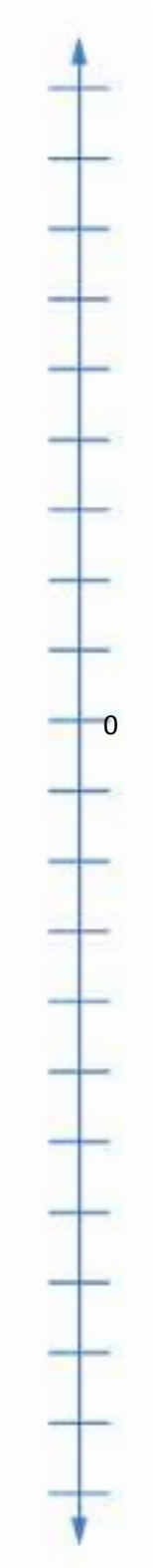

1) Number the number line. Write all positive numbers in black and all negative numbers in red.

2) What is the highest number on your number line? _____

3) What is the lowest number on your number lines? _____

4) Which is higher, -5 or -8? _____

5) Use the number line to compare the integers.

$4 \bigcirc -6$ $\qquad$ $-4 \bigcirc -7$

$-3 \bigcirc 2$ $\qquad$ $-1 \bigcirc -5$

6) Use the number line to order the integers from least to greatest.

$3, -7, \ 5, -4, \ 0$

$-4, -8, -3, -1, -6$

7) Compare using < or >

$4 \bigcirc -6$

$-18 \bigcirc -12$

$-15 \bigcirc -10$

$-17 \bigcirc 5$

$-125 \bigcirc -105$

$-98 \bigcirc -89$

8) Order from least to greatest.

$-45, \quad 38, \quad -32, \quad 41, \quad -36$

$-4, \quad -4.6, \quad -3.9, \quad -3, \quad -3.5$